Name: _____

Counting Up to 30

Fill in the missing numbers for each group of penguins.

a.

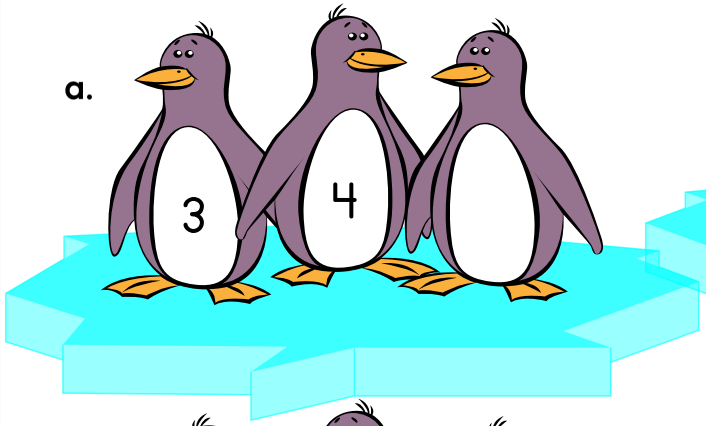

b.

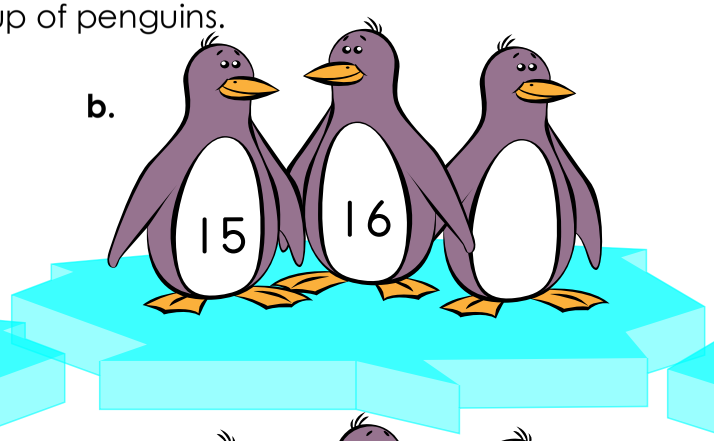

c.

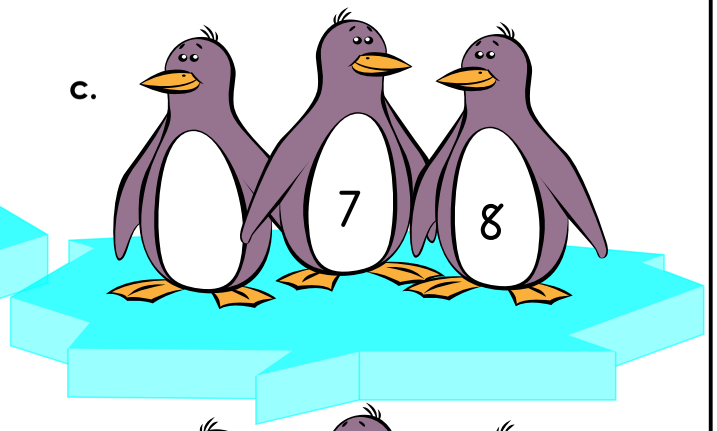

d.

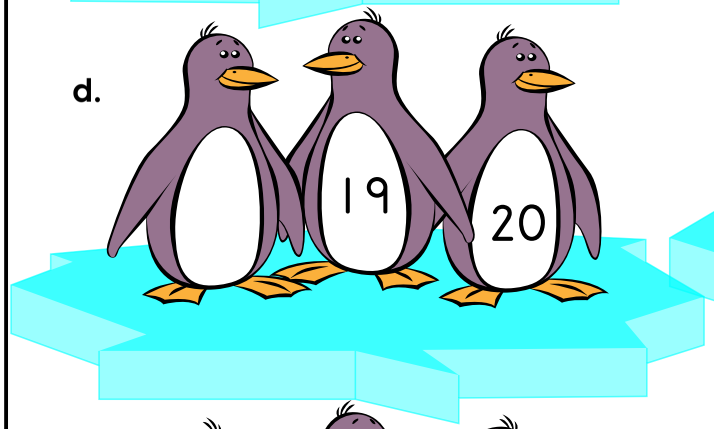

e.

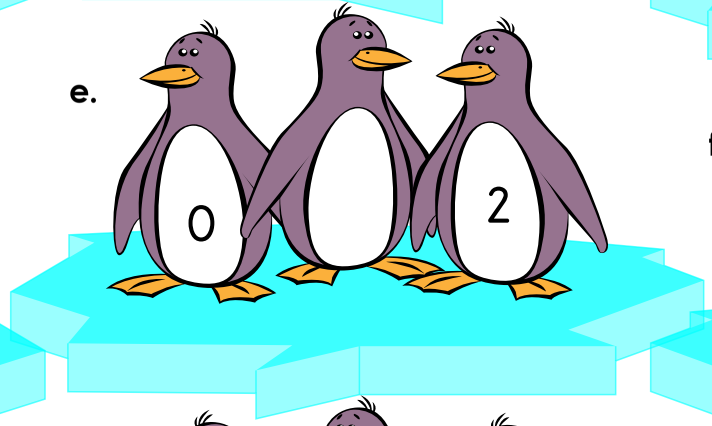

f.

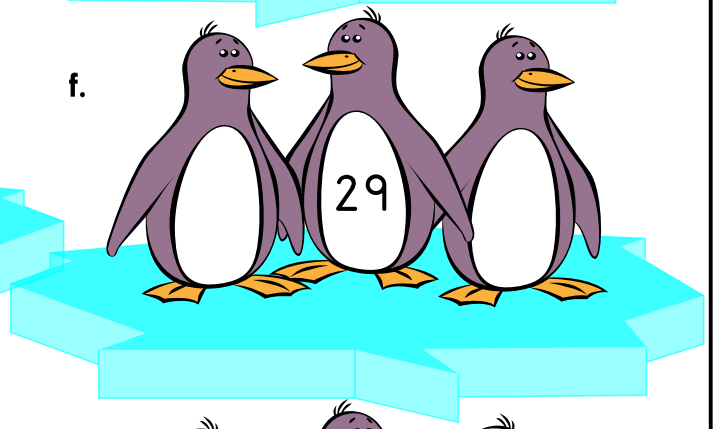

g.

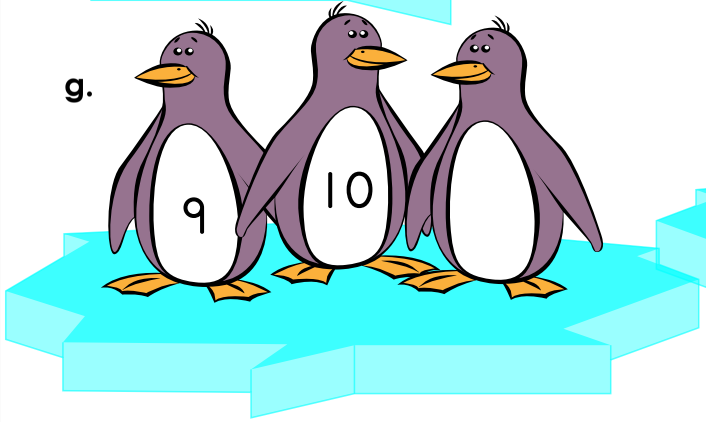

h.

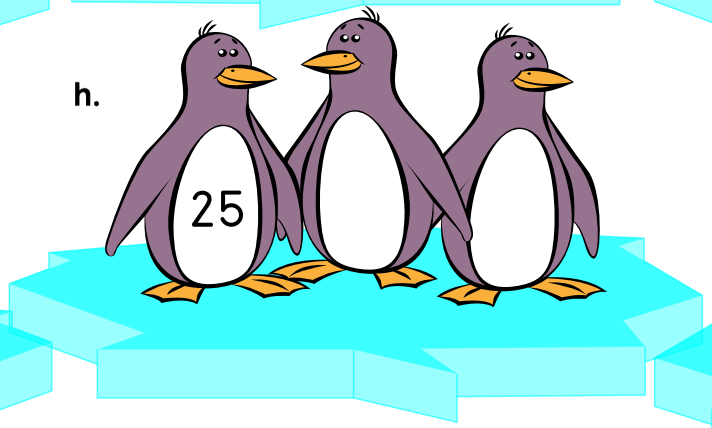

i.

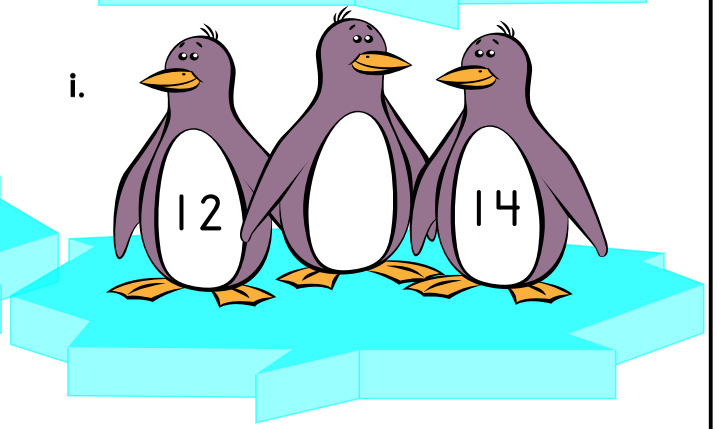

ANSWER KEY

Counting Up to 30

Fill in the missing numbers for each group of penguins.

a.

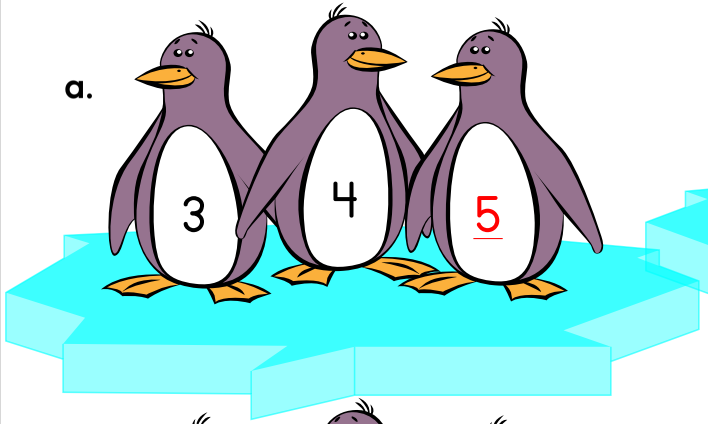

b.

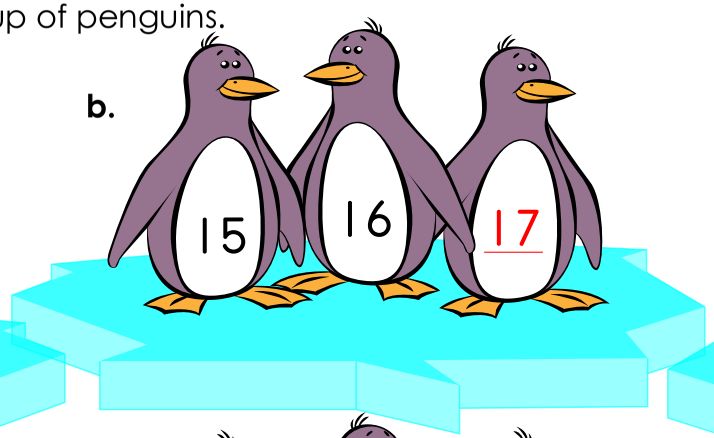

c.

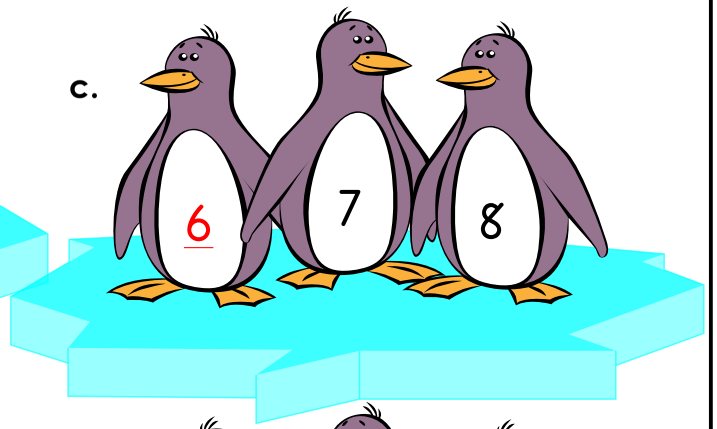

d.

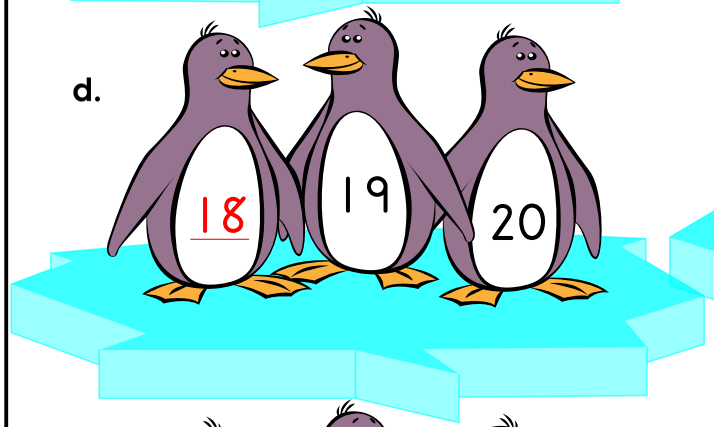

e.

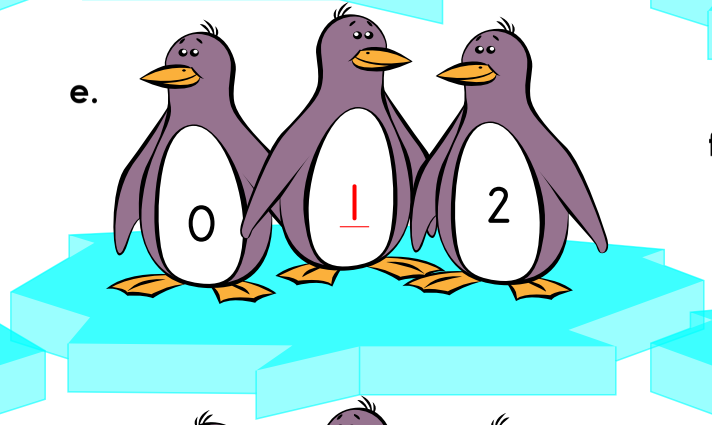

f.

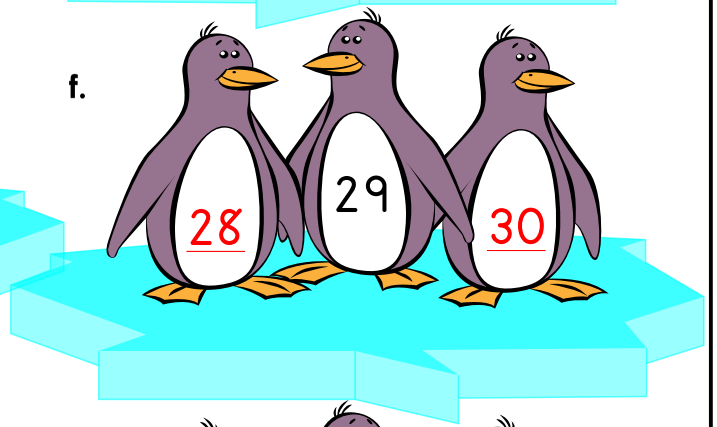

g.

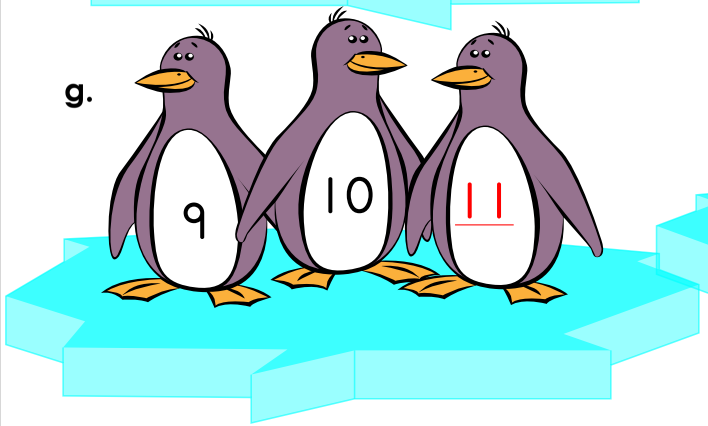

h.

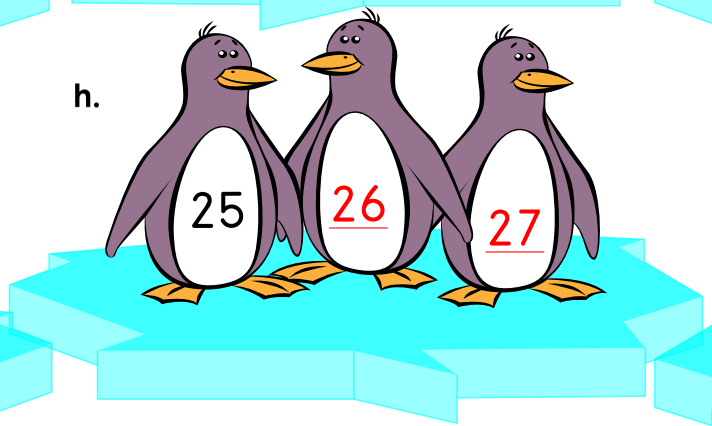

i.

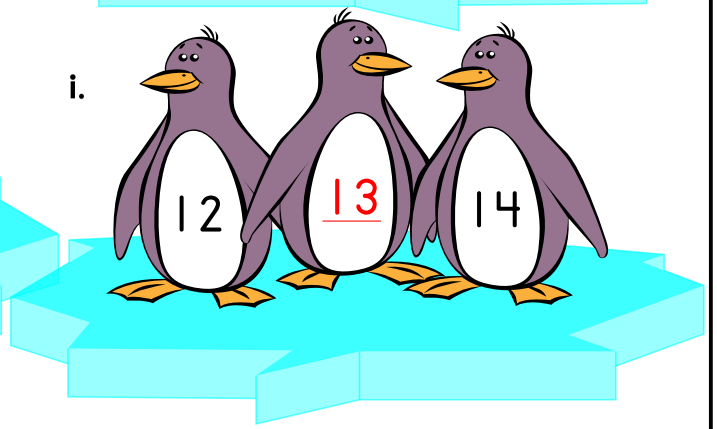